Dividing with a Numberline

Name:

Use the numberline to solve each problem. The first is marked for you.

1)

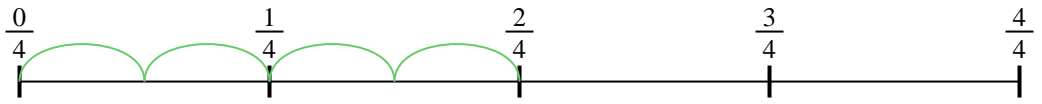

$\frac{2}{4} \div 4$

2)

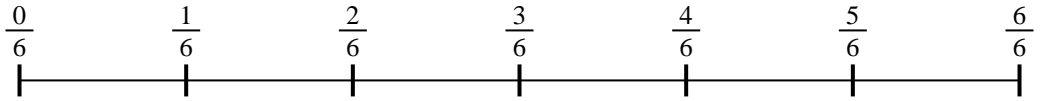

$\frac{5}{6} \div 3$

3)

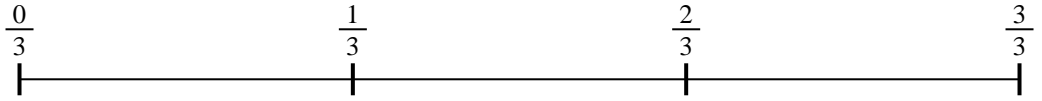

$\frac{2}{3} \div 5$

4)

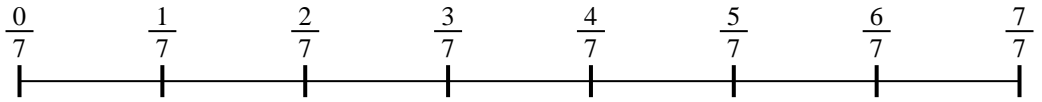

$\frac{3}{7} \div 3$

5)

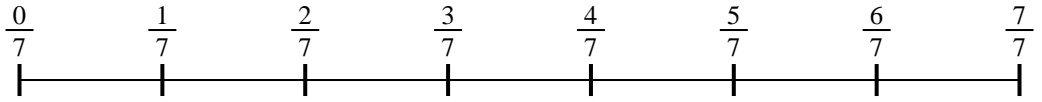

$\frac{4}{7} \div 3$

6)

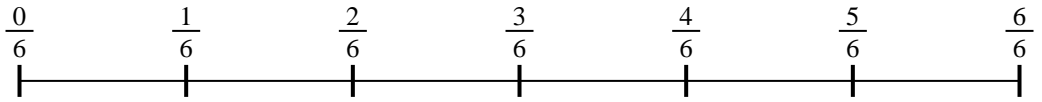

$\frac{3}{6} \div 4$

7)

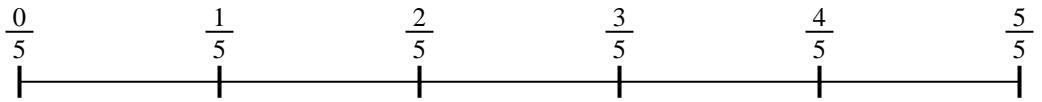

$\frac{4}{5} \div 4$

8)

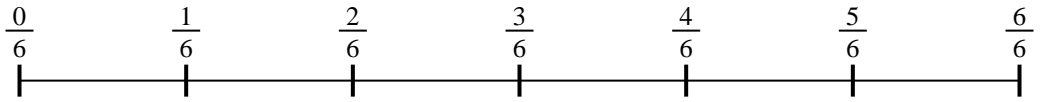

$\frac{5}{6} \div 4$

9)

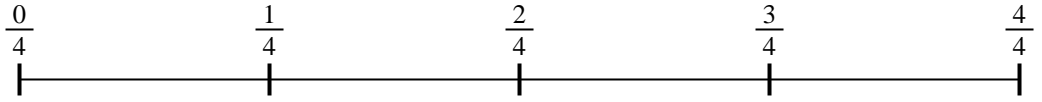

$\frac{2}{4} \div 2$

Answers

1. _____
2. _____
3. _____
4. _____
5. _____
6. _____
7. _____
8. _____
9. _____

1-9	89	78	67	56	44	33	22	11	0

Dividing with a Numberline

Name: **Answer Key**

Use the numberline to solve each problem. The first is marked for you.

1)

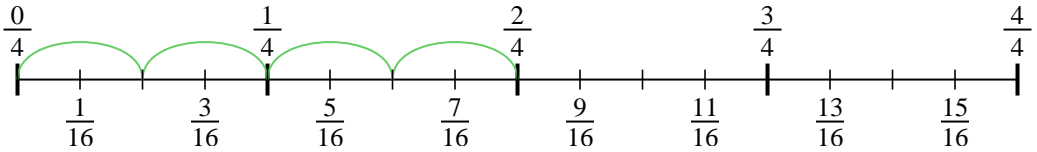

$\frac{2}{4} \div 4$

2)

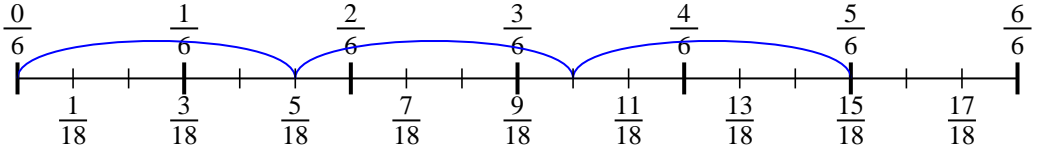

$\frac{5}{6} \div 3$

3)

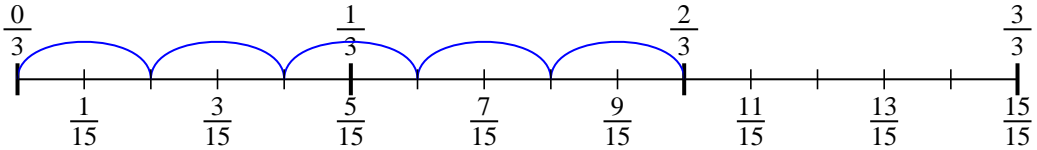

$\frac{2}{3} \div 5$

4)

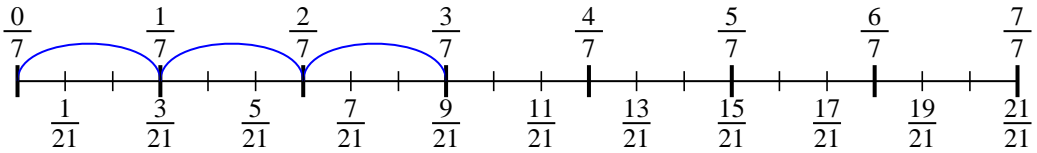

$\frac{3}{7} \div 3$

5)

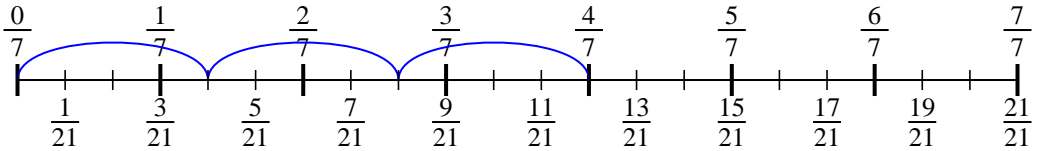

$\frac{4}{7} \div 3$

6)

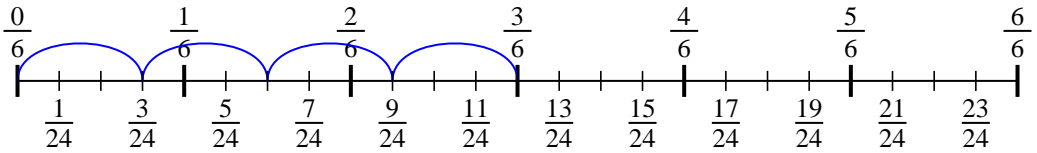

$\frac{3}{6} \div 4$

7)

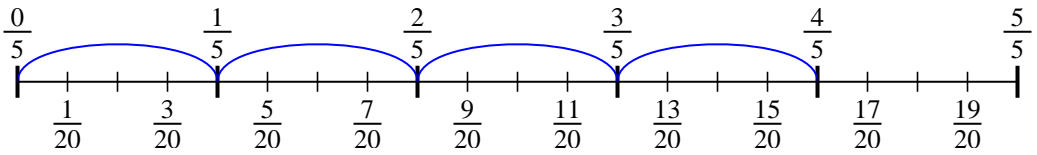

$\frac{4}{5} \div 4$

8)

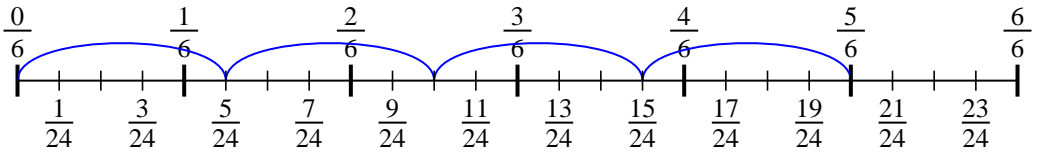

$\frac{5}{6} \div 4$

9)

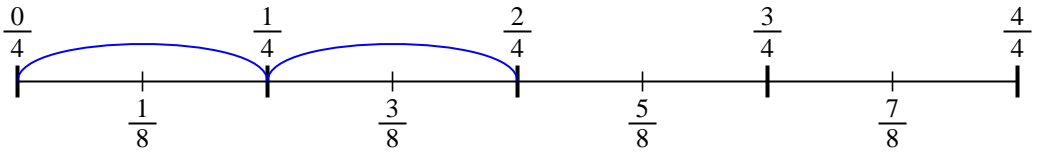

$\frac{2}{4} \div 2$

Answers

1. $\frac{2}{16}$
2. $\frac{5}{18}$
3. $\frac{2}{15}$
4. $\frac{3}{21}$
5. $\frac{4}{21}$
6. $\frac{3}{24}$
7. $\frac{4}{20}$
8. $\frac{5}{24}$
9. $\frac{2}{8}$

1-9	89	78	67	56	44	33	22	11	0

Dividing with a Numberline

Name:

Use the numberline to solve each problem. The first is marked for you.

$^{4}/_{20}$	$^{3}/_{21}$	$^{3}/_{24}$	$^{5}/_{24}$
$^{2}/_{8}$	$^{2}/_{16}$	$^{4}/_{21}$	$^{2}/_{15}$
$^{5}/_{18}$			

1)

2)

3)

4)

5)

6)

7)

8)

9)

Answers

1. _____
2. _____
3. _____
4. _____
5. _____
6. _____
7. _____
8. _____
9. _____

1-9	89	78	67	56	44	33	22	11	0